What's your favorite fall treat?
(Ask your classmates and put a tally mark for each answer in the right box)

Tally Marks	Tally Marks	Tally Marks	Tally Marks
Caramel Apples 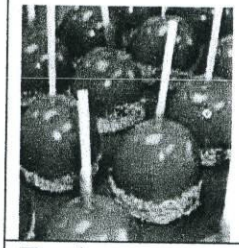	Pumpkin Pie 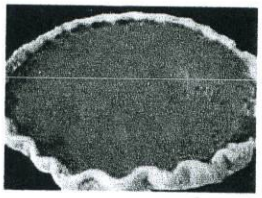	Hot Chocolate 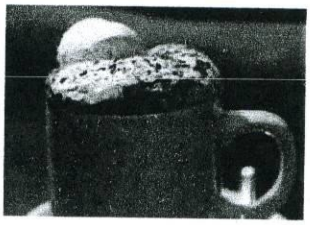	Candy Corn 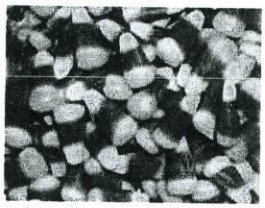
Total	Total	Total	Total

What treat had the most?_____

What treat had the least?_____

Write something about your graph?

_____

_____

_____