Name _____

The Joys Of Gingerbread
Counting by tens

Cookie Count

Each 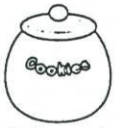

= 10 cookies.

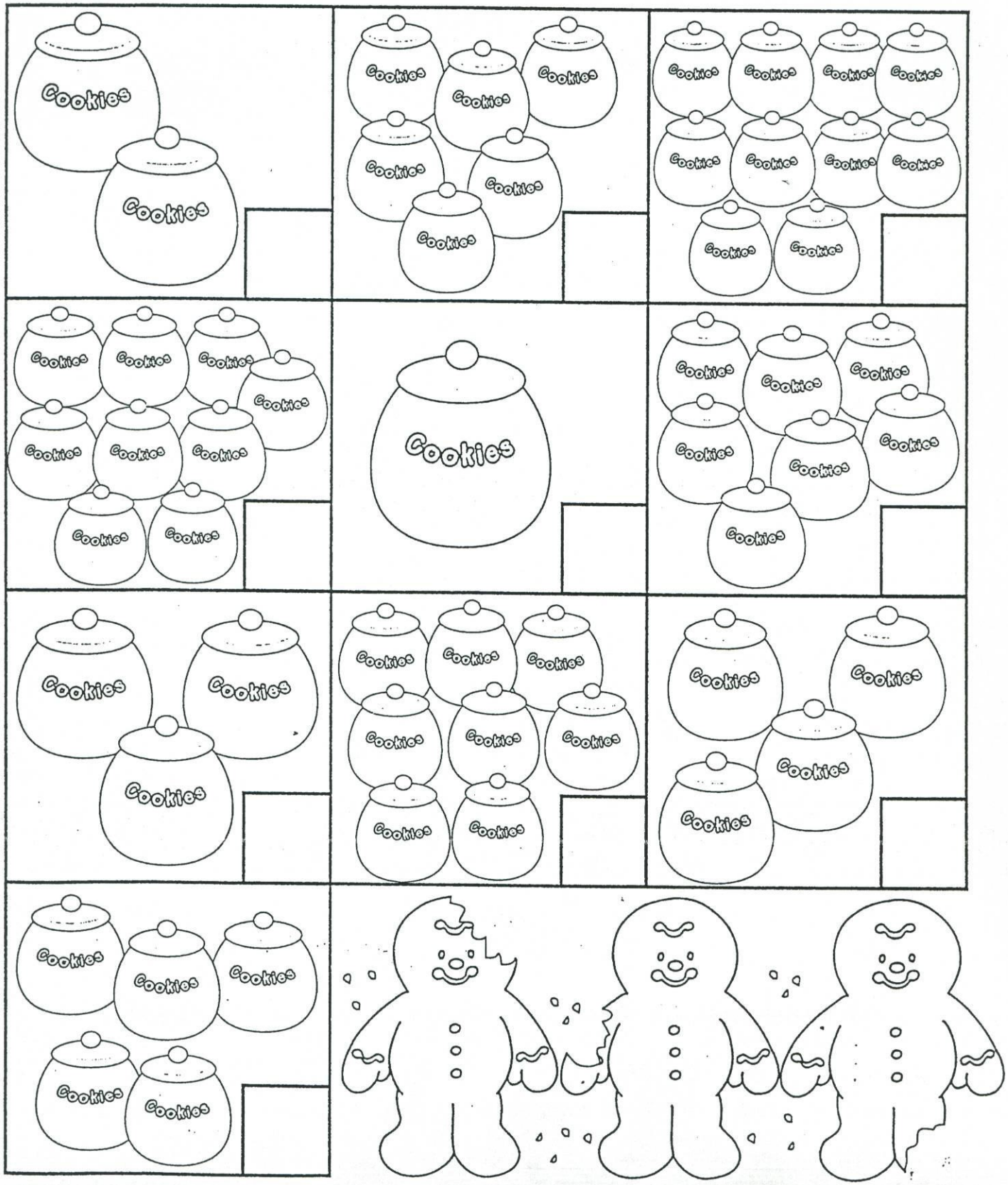

Count by tens. Write the number of cookies in each box.