Pattern Block Tree

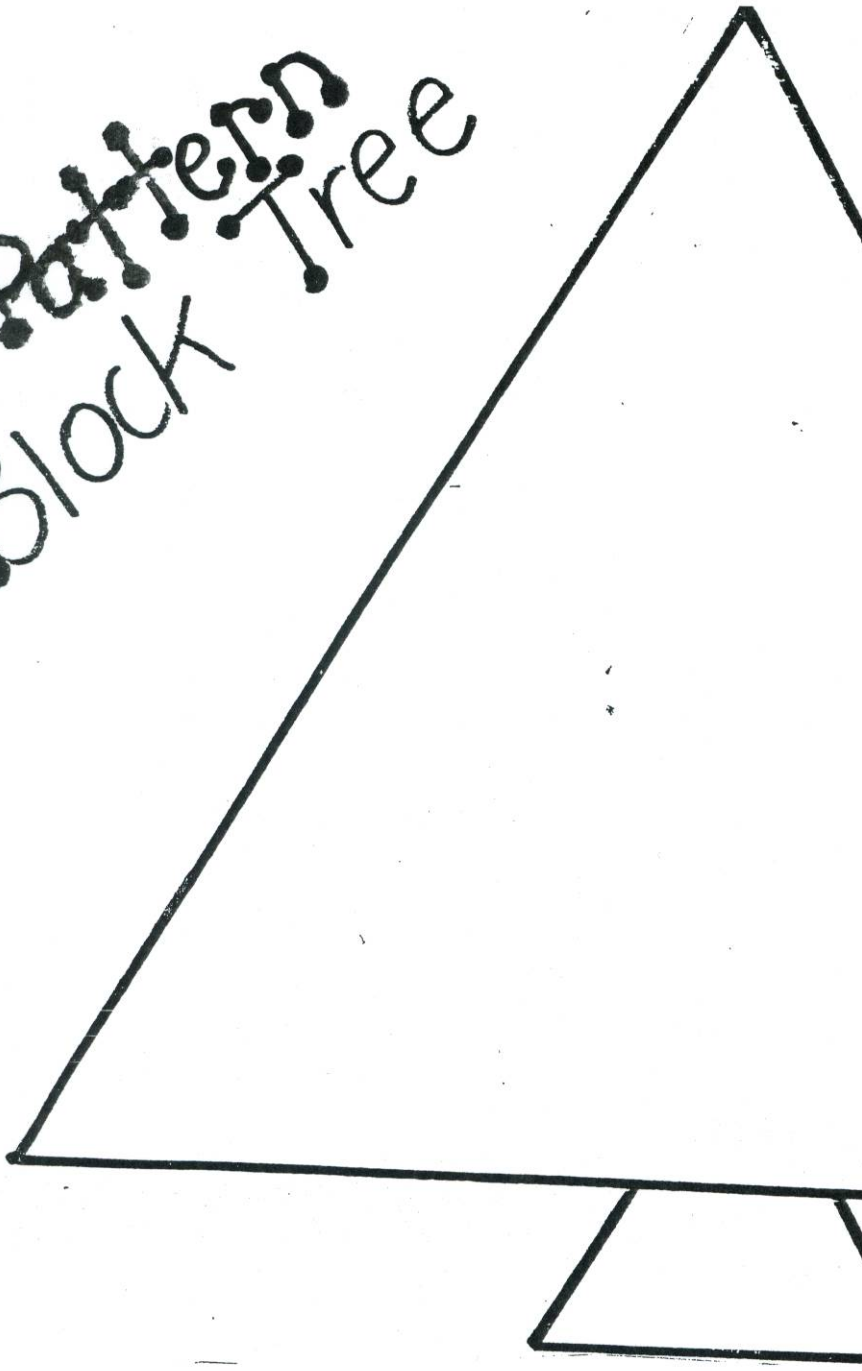

How many:

hexagon _____ trap

square _____ paralle

rhombus _____ tria

□ + △ = ___ ⬡ + ◊

△ + ⏢ = △ + △